Series **E1GFH/C**

Set No. 2

प्रश्न-पत्र कोड
Q.P. Code **61/C/2**

अनुक्रमांक / Roll No.

परीक्षार्थी प्रश्न-पत्र कोड को उत्तर-पुस्तिका के मुख-पृष्ठ पर अवश्य लिखें ।
Candidates must write the Q.P. Code on the title page of the answer-book.

इतिहास
HISTORY

निर्धारित समय : 3 घण्टे — अधिकतम अंक : 80

Time allowed : 3 hours — Maximum Marks : 80

	नोट		NOTE
(I)	कृपया जाँच कर लें कि इस प्रश्न-पत्र में मुद्रित पृष्ठ **21 + 1** मानचित्र हैं ।	(I)	Please check that this question paper contains **21** printed pages **+ 1** Map.
(II)	प्रश्न-पत्र में दाहिने हाथ की ओर दिए गए प्रश्न-पत्र कोड को परीक्षार्थी उत्तर-पुस्तिका के मुख-पृष्ठ पर लिखें ।	(II)	Q.P. Code given on the right hand side of the question paper should be written on the title page of the answer-book by the candidate.
(III)	कृपया जाँच कर लें कि इस प्रश्न-पत्र में **34** प्रश्न हैं ।	(III)	Please check that this question paper contains **34** questions.
(IV)	**कृपया प्रश्न का उत्तर लिखना शुरू करने से पहले, उत्तर-पुस्तिका में प्रश्न का क्रमांक अवश्य लिखें ।**	(IV)	**Please write down the serial number of the question in the answer-book before attempting it.**
(V)	इस प्रश्न-पत्र को पढ़ने के लिए 15 मिनट का समय दिया गया है । प्रश्न-पत्र का वितरण पूर्वाह्न में 10.15 बजे किया जाएगा । 10.15 बजे से 10.30 बजे तक छात्र केवल प्रश्न-पत्र को पढ़ेंगे और इस अवधि के दौरान वे उत्तर-पुस्तिका पर कोई उत्तर नहीं लिखेंगे ।	(V)	15 minute time has been allotted to read this question paper. The question paper will be distributed at 10.15 a.m. From 10.15 a.m. to 10.30 a.m., the students will read the question paper only and will not write any answer on the answer-book during this period.

Get More Learning Materials Here : CLICK HERE www.studentbro.in

सामान्य निर्देश :

निम्नलिखित निर्देशों को बहुत सावधानी से पढ़िए और उनका सख़्ती से पालन कीजिए :

(i) *इस प्रश्न-पत्र में **34** प्रश्न हैं । **सभी** प्रश्न **अनिवार्य** हैं ।*

(ii) *यह प्रश्न–पत्र **पाँच** खण्डों में विभाजित है – **क, ख, ग, घ** एवं **ङ** ।*

(iii) ***खण्ड क** में प्रश्न संख्या **1** से **21** तक बहुविकल्पीय (MCQ) प्रकार के **एक-एक** अंक के प्रश्न हैं ।*

(iv) ***खण्ड ख** में प्रश्न संख्या **22** से **27** तक अति लघु-उत्तरीय (SA) प्रकार के **तीन-तीन** अंकों के प्रश्न हैं । इन प्रश्नों के उत्तर 60 से 80 शब्दों की शब्द सीमा में लिखे जाने चाहिए ।*

(v) ***खण्ड ग** में प्रश्न संख्या **28** से **30** तक दीर्घ-उत्तरीय (LA) प्रकार के **आठ-आठ** अंकों के प्रश्न हैं । इन प्रश्नों के उत्तर 300 से 350 शब्दों की शब्द सीमा में लिखे जाने चाहिए ।*

(vi) ***खण्ड घ** में प्रश्न संख्या **31** से **33** तक स्रोत-आधारित प्रश्न, जिनमें तीन उप-प्रश्न हैं । प्रत्येक **चार-चार** अंकों के प्रश्न हैं ।*

(vii) ***खण्ड ङ** में प्रश्न संख्या **34** मानचित्र-आधारित **पाँच** अंकों का प्रश्न है जिसमें महत्त्वपूर्ण परीक्षण वस्तुओं की पहचान और स्थान शामिल हैं । इस मानचित्र को उत्तर-पुस्तिका के साथ संलग्न करें ।*

(viii) *प्रश्न–पत्र में समग्र विकल्प नहीं दिया गया है । यद्यपि कुछ प्रश्नों में आंतरिक विकल्प का प्रावधान दिया गया है । इन प्रश्नों में से केवल एक ही प्रश्न का उत्तर लिखा जाए ।*

(ix) *इसके अतिरिक्त, प्रत्येक खण्ड एवं प्रश्नों के साथ, जहाँ आवश्यक हैं, निर्देश दिए गए हैं ।*

खण्ड क

(बहुविकल्पीय प्रकार के प्रश्न) ***21×1=21***

1. निम्नलिखित को सुमेलित कीजिए :

	सूची I (बौद्ध ग्रंथ)		*सूची II* (मुख्य विषय)
A.	विनय पिटक	I.	द्वीप का इतिहास
B.	अभिधम्म पिटक	II.	मठों के नियम
C.	सुत्त पिटक	III.	बौद्ध दर्शन और टीकाएँ
D.	दीपवंश	IV.	बौद्ध शिक्षाएँ

विकल्प :

	A	**B**	**C**	**D**
(a)	I	II	III	IV
(b)	II	III	IV	I
(c)	III	IV	II	I
(d)	IV	I	III	II

Get More Learning Materials Here : CLICK HERE www.studentbro.in

General Instructions :

Read the following instructions very carefully and strictly follow them :

(i) *This question paper contains **34** questions. **All** questions are **compulsory**.*

(ii) *This question paper is divided into **five** Sections – **A, B, C, D** and **E**.*

(iii) *In **Section A** – Questions no. **1** to **21** are Multiple Choice (MCQ) type questions, carrying **1** mark each.*

(iv) *In **Section B** – Questions no. **22** to **27** are Short Answer (SA) type questions, carrying **3** marks each. Answers to these questions should not exceed 60 to 80 words.*

(v) *In **Section C** – Questions no. **28** to **30** are Long Answer (LA) type questions carrying **8** marks each. Answers to these questions should not exceed 300 to 350 words.*

(vi) *In **Section D** – Questions no. **31** to **33** are Source-based questions with three sub-questions of **4** marks each.*

(vii) *In **Section E** – Question no. **34** is Map-based question carrying **5** marks that includes the identification and location of significant test items. Attach the map with the answer book.*

(viii) *There is no overall choice in the question paper. However, an internal choice has been provided in few questions. Only one of the choices in such questions has to be attempted.*

(ix) *In addition to this, separate instructions are given with each section and question, wherever necessary.*

SECTION A

(Multiple Choice Type Questions) ***21×1=21***

1. Match the following :

	List I (Buddhist Text)		*List II (Primary Theme)*
A.	Vinaya Pitaka	I.	Chronicle of island
B.	Abhidhamma Pitaka	II.	Rules of monastic order
C.	Sutta Pitaka	III.	Buddhist philosophy and commentaries
D.	Dipavamsa	IV.	Buddhist teachings

Options :

	A	**B**	**C**	**D**
(a)	I	II	III	IV
(b)	II	III	IV	I
(c)	III	IV	II	I
(d)	IV	I	III	II

Get More Learning Materials Here : CLICK HERE www.studentbro.in

2. निम्नलिखित में से कौन भारतीय पुरातात्त्विक सर्वेक्षण के पहले महानिदेशक थे और जिन्हें भारतीय पुरातत्त्व का जनक भी कहा जाता है ?

(a) आर.ई.एम. व्हीलर

(b) अलेक्ज़ैंडर कनिंघम

(c) जॉन मार्शल

(d) जी.एफ. डेल्स

3. निम्नलिखित में से सातवाहन वंश के किस सबसे प्रसिद्ध शासक को अनूठा ब्राह्मण माना जाता था ?

(a) राजा वसिथि-पुत सिरि पुलुमायि

(b) राजा हरिति-पुत विनहुकद

(c) राजा मधारि-पुत स्वामी सकसेन

(d) राजा गौतमी-पुत सिरी सातकनि

4. निम्नलिखित में से किस वंश ने पहली बार सोने के सिक्कों के उपयोग से अपनी उच्च स्थिति का दावा किया ?

(a) गुप्त वंश (b) कुषाण वंश

(c) मौर्य वंश (d) चेर वंश

5. निम्नलिखित कथनों में से कौन-सा अशोक के अभिलेख की भाषाओं के बारे में सही है ?

(a) अधिकांश अभिलेख प्राकृत भाषा में थे ।

(b) श्रीलंकाई अभिलेखों में अरामेइक और यूनानी भाषा का उपयोग किया गया था ।

(c) प्राकृत के अधिकांश अभिलेख देवनागरी लिपि में लिखे गए थे ।

(d) अफगानिस्तान में मिले अभिलेखों में ब्राह्मी लिपि का प्रयोग किया गया था ।

6. निम्नलिखित कथनों को पढ़िए और सही विकल्प का चयन कीजिए :

(i) प्रयाग प्रशस्ति गुप्त शासकों को जानने का एक स्रोत है ।

(ii) यह समुद्रगुप्त की प्रशंसा में रचित है ।

(iii) इसकी रचना संस्कृत में हुई थी ।

(iv) इसकी रचना भाणभट्ट द्वारा की गई ।

विकल्प :

(a) (i), (ii) और (iv) (b) (i), (iii) और (iv)

(c) (ii), (iii) और (iv) (d) (i), (ii) और (iii)

Get More Learning Materials Here : CLICK HERE www.studentbro.in

2. Who among the following was the first Director General of the Archaeological Survey of India and often called as the Father of Indian Archaeology ?

(a) R.E.M. Wheeler

(b) Alexander Cunningham

(c) John Marshall

(d) G.F. Dales

3. Who among the following was the best ruler of the Satavahana dynasty who claimed to be a unique Brahmana ?

(a) Raja Vasithi-puta Siri Pulumayi

(b) Raja Hariti-puta Vinhukada

(c) Raja Madhari-puta Svami Sakasena

(d) Raja Gotami-puta Siri Satakani

4. Which dynasty among the following was the first to use gold coins to claim their higher status ?

(a) Gupta dynasty (b) Kushana dynasty

(c) Maurya dynasty (d) Chera dynasty

5. Which of the following statements is correct about the languages of Asokan inscription ?

(a) Most inscriptions were in Prakrit language.

(b) Aramaic and Greek languages were used in Sri Lankan inscriptions.

(c) Most Prakrit inscriptions were written in Devanagri script.

(d) Brahmi Script was used in inscriptions in Afghanistan.

6. Read the following statements and select the correct option :

(i) The Prayaga Prashasti is a source to know about Gupta rulers.

(ii) It was composed in praise of Samudragupta.

(iii) It was composed in Sanskrit.

(iv) It was composed by Banabhatta.

Options :

(a) (i), (ii) and (iv) (b) (i), (iii) and (iv)

(c) (ii), (iii) and (iv) (d) (i), (ii) and (iii)

Get More Learning Materials Here : CLICK HERE www.studentbro.in

7. निम्नलिखित में से कौन-सा सही सुमेलित है ?

(a) हज़ार राम मंदिर – तमिलनाडु में

(b) चिदम्बरम मंदिर – बेलूर में

(c) बृहदेश्वर मंदिर – तंजावूर में

(d) चन्नकेशव मंदिर – विजयनगर में

8. 1333 में इब्न बतूता के भारत पहुँचने पर निम्नलिखित में से कौन दिल्ली का सुल्तान था ?

(a) इब्राहिम लोदी (b) मोहम्मद बिन तुगलक

(c) अलाउद्दीन खिलजी (d) रज़िया सुल्तान

9. निम्नलिखित में से अलवारों का प्रमुख संकलन या रचना कौन-सी है ?

(a) सूर्य सिद्धांत (b) नलयिरादिव्यप्रबंधम्

(c) तवरम (d) महाभाष्य

10. निम्नलिखित में से किस गवर्नर जनरल ने 'एनफ़ील्ड राइफ़लों' का इस्तेमाल शुरू किया जो 1857 के विद्रोह का एक कारण भी बना ?

(a) वेलेज़ली (b) हार्डिंग

(c) डलहौजी (d) बेंटिंक

11. संथाल विद्रोह के बारे में निम्नलिखित में से कौन-सा कथन सही ***नहीं*** है ?

(a) अंग्रेज़ों द्वारा संथालों को 'दामिन-ई-कोह' ज़मीन दी गई ।

(b) संथालों ने ज़मींदारों और अंग्रेज़ों के विरुद्ध विद्रोह किया ।

(c) सिद्धू मांझी ने संथालों का नेतृत्व किया ।

(d) संथालों ने पहाड़ियों और अंग्रेज़ों को विद्रोह में हरा दिया ।

12. निम्नलिखित में से सही विकल्प का चयन कीजिए :

विजयनगर के घोड़ा व्यापारियों के स्थानीय समूहों को _____ भी कहा जाता था ।

(a) कुदिरई चेट्टी (b) वणिक

(c) सेट्ठी (d) सत्थवाह

Get More Learning Materials Here : CLICK HERE www.studentbro.in

7. Which of the following is correctly matched ?

(a) Hazara Rama Temple – at Tamil Nadu

(b) Chidambaram Temple – at Belur

(c) Brihadishvara Temple – at Thanjavur

(d) Chennakeshava Temple – at Vijayanagar

8. Who among the following was the Sultan of Delhi, when Ibn Battuta reached India in 1333 ?

(a) Ibrahim Lodi (b) Mohammad Bin Tughlaq

(c) Allauddin Khilji (d) Razia Sultan

9. Which one of the following is the major anthology or composition of Alvars ?

(a) Surya Siddhanta (b) Nalayira Divyaprabandham

(c) Tevaram (d) Mahabhashya

10. Who among the following Governor Generals introduced 'The Enfield Rifles' which became a cause of the Revolt of 1857 ?

(a) Wellesley (b) Hardinge

(c) Dalhousie (d) Bentinck

11. Which of the following statements is ***not*** correct about Santhal Rebellion ?

(a) 'Damin-i-koh' lands were given by British to Santhals.

(b) Santhals rebelled against Zamindars and Britishers.

(c) Sidhu Manjhi was the leader of the Santhals.

(d) Santhals defeated Paharias and British in the Revolt.

12. Choose the correct option from the following :

Local communities of horse merchants of Vijayanagar were also known as _____.

(a) Kudirai Chettis (b) Vanik

(c) Setthis (d) Satthavahas

Get More Learning Materials Here : CLICK HERE www.studentbro.in

13.

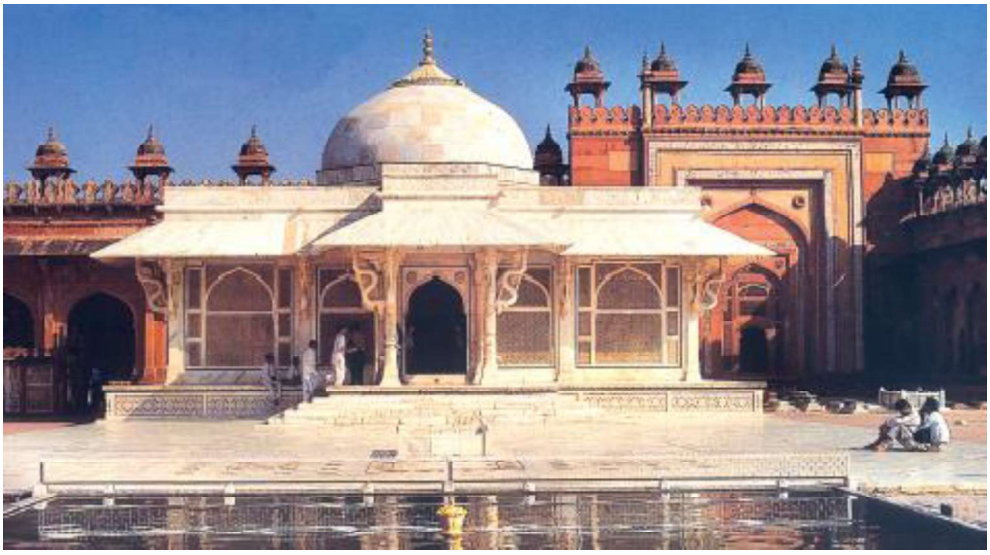

निम्नलिखित विकल्पों में से दिए गए चित्र की पहचान कीजिए :

(a) निज़ामुद्दीन औलिया की दरगाह, दिल्ली में
(b) शेख सलीम चिश्ती की दरगाह, फतेहपुर सिकरी में
(c) हाजी अली दरगाह, बॉम्बे (मुंबई) में
(d) हज़रतबल दरगाह, श्रीनगर में

नोट : *निम्नलिखित प्रश्न केवल **दृष्टिबाधित परीक्षार्थियों** के लिए प्र. सं. **13** के स्थान पर है :*

निम्नलिखित में से किस गुरु ने बाबा गुरु नानक देव की बानी को 'आदि ग्रंथ साहिब' में संकलित किया ?

(a) गुरु अर्जन देव (b) गुरु तेग बहादुर
(c) गुरु गोबिंद सिंह (d) गुरु अंगद देव

14. नीचे दो कथन दिए गए हैं, अभिकथन (A) और कारण (R) । निम्नलिखित को ध्यानपूर्वक पढ़िए और सही विकल्प का चयन कीजिए :

अभिकथन (A) : संविधान सभा में हुई चर्चाएँ जनमत द्वारा व्यक्त की गई राय से भी प्रभावित थीं ।

कारण (R) : सामूहिक सहभागिता बनाने के लिए जनता से सुझाव भी आमंत्रित किए जाते थे ।

(a) अभिकथन (A) और कारण (R) दोनों सही हैं और कारण (R), अभिकथन (A) की सही व्याख्या करता है ।
(b) अभिकथन (A) और कारण (R) दोनों सही हैं, परन्तु कारण (R), अभिकथन (A) की सही व्याख्या ***नहीं*** करता है ।
(c) अभिकथन (A) सही है, परन्तु कारण (R) ग़लत है ।
(d) अभिकथन (A) ग़लत है, परन्तु कारण (R) सही है ।

Get More Learning Materials Here : CLICK HERE www.studentbro.in

13.

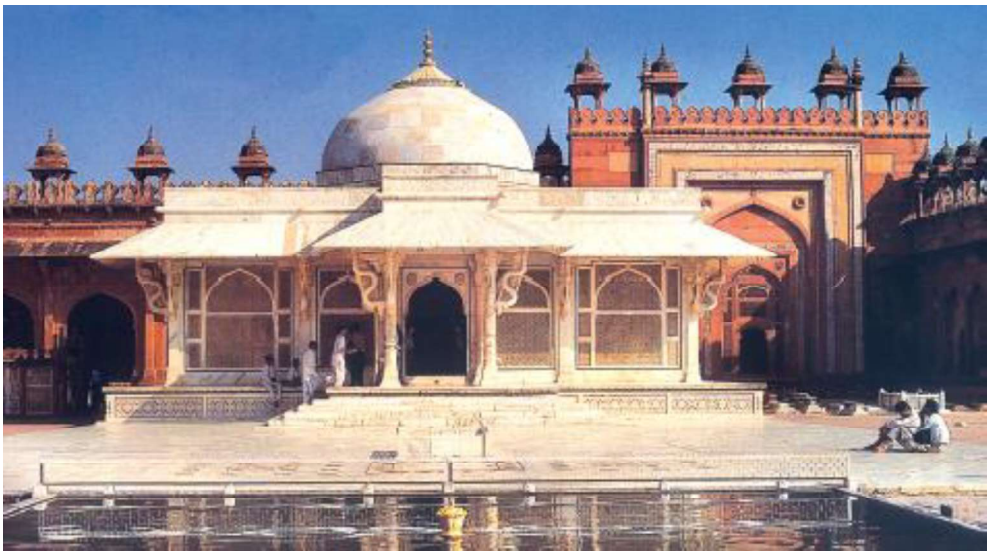

Identify the following image from the following options :

(a) Dargah of Nizamuddin Aulia in Delhi

(b) Dargah of Shaikh Salim Chishti in Fatehpur Sikri

(c) Dargah Haji Ali in Bombay (Mumbai)

(d) Dargah Hazratbal in Srinagar

Note : *The following question is for the* ***Visually Impaired Candidates,*** *only in lieu of Q. No.* ***13*** *:*

Who among the following Gurus compiled Baba Guru Nanak's hymns in 'Adi Granth Sahib' ?

(a) Guru Arjan Dev (b) Guru Teg Bahadur

(c) Guru Gobind Singh (d) Guru Angad Dev

14. Two statements as Assertion (A) and Reason (R) are given below. Read the following carefully and choose the correct option :

Assertion (A) : The discussions within the Constituent Assembly were also influenced by the opinion expressed by the public.

Reason (R) : Public was also asked to send in their views on what needed to be done.

(a) Both Assertion (A) and Reason (R) are true and Reason (R) is the correct explanation of the Assertion (A).

(b) Both Assertion (A) and Reason (R) are true, but Reason (R) is ***not*** the correct explanation of the Assertion (A).

(c) Assertion (A) is true, but Reason (R) is false.

(d) Assertion (A) is false, but Reason (R) is true.

Get More Learning Materials Here : CLICK HERE www.studentbro.in

15. निम्नलिखित में से कौन-सा सही सुमेलित है ?

	स्तंभ I (संविधान सभा के सदस्य)	*स्तंभ II* (उनका क्षेत्र)
(a)	के.एम. मुंशी	मध्य प्रांत
(b)	के.जे. खाण्डेरकर	गुजरात
(c)	बी. पोकर बहादुर	मद्रास
(d)	आर.वी. धुलेकर	पंजाब

16. निम्नलिखित को सुमेलित कीजिए :

	स्तंभ I (मुगल समाज में लोग)		*स्तंभ II* (भूमिका)
A.	सराफ़	I.	राजस्व वसूली करने वाले
B.	अमील-गुज़ार	II.	मुद्रा की फेर बदल करने वाले
C.	खुद-काश्त	III.	गाँव का मुखिया
D.	मुकद्दम	IV.	गाँव में रहने वाले किसान

विकल्प :

	A	**B**	**C**	**D**
(a)	IV	II	III	I
(b)	I	III	II	IV
(c)	III	IV	I	II
(d)	II	I	IV	III

17. *"1859 में, अंग्रेज़ों द्वारा एक कानून पारित किया गया जिसके अनुसार ऋणदाता और रैयत के बीच हस्ताक्षरित ऋणपत्र केवल तीन वर्षों के लिए मान्य होता था ।"* निम्नलिखित विकल्पों में से उस कानून को पहचानिए ।

(a) एकमुश्त बंदोबस्त
(b) भारतीय प्रेस अधिनियम
(c) सूर्यास्त कानून
(d) परिसीमन कानून

18. 'शाह मल' को स्थानीय स्तर पर 'राजा' क्यों माना जाता था ? नीचे दिए गए विकल्पों में से सही कारण की पहचान कीजिए ।

(a) उन्हें एक प्रेरित पैगम्बर माना जाता था ।
(b) उसने चिनहाट के संघर्ष में हेनरी लॉरेंस को हराया ।
(c) वह झगड़ों और विवादों का फैसला करता था ।
(d) उसे कोई हरा नहीं सकता था क्योंकि उसके पास जादुई शक्तियाँ थीं ।

Get More Learning Materials Here : CLICK HERE www.studentbro.in

15. Which of the following is correctly matched ?

	Column I (Members of the Constituent Assembly)	*Column II (Their Region)*
(a)	K.M. Munshi	Central Province
(b)	K.J. Khanderkar	Gujarat
(c)	B. Pocker Bahadur	Madras
(d)	R.V. Dhulekar	Punjab

16. Match the following :

	Column I (People in Mughal Society)		*Column II (Role)*
A.	Shroff	I.	Revenue Collector
B.	Amil-Guzar	II.	Money Changers
C.	Khud-Kashta	III.	Village Headman
D.	Muqaddam	IV.	Resident Cultivators

Options :

	A	**B**	**C**	**D**
(a)	IV	II	III	I
(b)	I	III	II	IV
(c)	III	IV	I	II
(d)	II	I	IV	III

17. *"In 1859, the British passed a law that stated that the loan bonds signed between moneylenders and ryots would have a validity for three years."* Identify the law from the following options.

(a) Summary Settlement (b) Indian Press Act
(c) Sunset Law (d) Limitation Law

18. Why was 'Shah Mal' locally acknowledged as 'Raja' ? Identify the correct reason from the options given below.

(a) He was considered as an inspired prophet.
(b) He defeated Henry Lawrence in Battle of Chinhat.
(c) He settled disputes and dispensed judgements.
(d) He was invincible as he had magical powers.

Get More Learning Materials Here : CLICK HERE www.studentbro.in

19. दी गई जानकारी की सहायता से *महाभारत* के पात्र की पहचान कीजिए और सही विकल्प का चयन कीजिए ।

- वह कुंती का बेटा था ।
- उसका विवाह हिडिम्बा से हुआ ।
- वह घटोत्कच का पिता था ।

विकल्प :

(a) युधिष्ठिर (b) भीम

(c) अर्जुन (d) नकुल

20. निम्नलिखित में से कौन-सा विषय भारतीय संघवाद के त्रिसूत्रीय सूचियों का भाग ***नहीं*** है ?

(a) केन्द्रीय विषय (b) अवशिष्ट विषय

(c) राज्य विषय (d) समवर्ती विषय

21. भारतीय उपमहाद्वीप में यात्रा करने आए यात्रियों के विषय में निम्नलिखित में से कौन-सा कथन सही ***नहीं*** है ?

(a) 1440 के दशक में रज़्ज़ाक समरकंदी ने दक्षिण भारत का दौरा किया ।

(b) इब्न जुज़ाई ने इब्न बतूता का श्रुतिलेख लिखा ।

(c) फ्राँस्वा बर्नियर ने भूमि पर राजकीय स्वामित्व का वर्णन किया ।

(d) अल-बिरूनी ने नारियल और पान का वर्णन किया ।

खण्ड ख

(लघु-उत्तरीय प्रकार के प्रश्न) *6×3=18*

22. प्रारंभिक भारतीय इतिहास में छठी शताब्दी ई.पू. को एक महत्त्वपूर्ण परिवर्तनकारी काल क्यों माना जाता था ? स्पष्ट कीजिए । *3*

23. (क) विजयनगर साम्राज्य के किलेबंदी की विशिष्टता की परख कीजिए । *3*

अथवा

(ख) विजयनगर साम्राज्य के इतिहास में कॉलिन मैकेंज़ी के योगदान का विश्लेषण कीजिए । *3*

24. सहायक संधि किसने तैयार की ? इस संधि के प्रावधानों का वर्णन कीजिए । *1+2=3*

Get More Learning Materials Here : CLICK HERE www.studentbro.in

19. Identify the character of *Mahabharata* with the help of the given information and select the correct option.

- Was the son of Kunti.
- Was married to Hidimba.
- Was father of Ghatotkacha.

Options :

(a) Yudhisthira (b) Bhima

(c) Arjuna (d) Nakul

20. Which one of the following subjects is ***not*** a part of three list formula of Indian Federalism ?

(a) Union subjects (b) Residuary subjects

(c) State subjects (d) Concurrent subjects

21. Which one of the following statements about travellers, travelling in the Indian subcontinent is ***not*** correct ?

(a) Razzaq Samarqandi visited South India in 1440s.

(b) Ibn Juzayy wrote the stories of Ibn Battuta.

(c) Francois Bernier described crown ownership of land.

(d) Al-Biruni has described the Coconut and Paan.

SECTION B

(Short-Answer Type Questions) *6×3=18*

22. Why was the sixth century BCE often regarded as a major turning point in early Indian History ? Explain. *3*

23. (a) Examine the uniqueness of the fortification of the Vijayanagar empire. *3*

OR

(b) Analyse the contribution of Colin Mackenzie towards the history of Vijayanagar. *3*

24. Who introduced Subsidiary Alliance ? Describe the provisions of this Alliance. *1+2=3*

Get More Learning Materials Here : CLICK HERE www.studentbro.in

25. (क) संविधान सभा के कुछ सदस्यों ने मजबूत केन्द्र सरकार का पक्ष क्यों लिया था ? स्पष्ट कीजिए । *3*

अथवा

(ख) जवाहर लाल नेहरू का 'उद्देश्य प्रस्ताव' ऐतिहासिक प्रस्ताव क्यों माना गया ? स्पष्ट कीजिए । *3*

26. "भक्ति परंपरा की सबसे महत्त्वपूर्ण विशेषताओं में से एक महिलाओं की उपस्थिति थी ।" अलवार और नयनार परंपरा के उदाहरणों से इस कथन को स्पष्ट कीजिए । *3*

27. प्राचीन भारत में वर्ण व्यवस्था से बाहर माने जाने वाले लोगों पर चीनी यात्रियों के विचारों की परख कीजिए । *3*

खण्ड ग

(दीर्घ-उत्तरीय प्रकार के प्रश्न) ***3×8=24***

28. (क) स्तूपों को क्यों बनाया गया था ? साँची के स्तूप की मूर्तिकला की कुछ विशेषताओं का वर्णन कीजिए । *2+6=8*

अथवा

(ख) साँची के स्तूप की मुख्य स्थापत्य-कला की विशेषताओं की व्याख्या कीजिए । भोपाल की बेगमों ने इस स्तूप के संरक्षण में क्या भूमिका निभाई ? स्पष्ट कीजिए । *4+4=8*

29. (क) मुगल ग्रामीण समाज में महिलाओं के जीवन की व्याख्या कीजिए । *8*

अथवा

(ख) "भू-राजस्व मुगल साम्राज्य की आर्थिक बुनियाद थी ।" इस कथन की व्याख्या कीजिए । *8*

30. (क) महात्मा गाँधी के राजनीतिक जीवन के पुनर्निर्माण के लिए निम्नलिखित स्रोतों की शक्तियों और सीमाओं का विश्लेषण कीजिए : *4×2=8*

(i) लेखन और भाषण

(ii) आत्मकथाएँ

(iii) सरकारी रिकॉर्ड

(iv) अख़बार

अथवा

(ख) "महात्मा गाँधी ने राष्ट्रीय आंदोलन को जन आंदोलन में परिवर्तित कर दिया ।" 'भारत छोड़ो आंदोलन' के संदर्भ में इस कथन का मूल्यांकन कीजिए । *8*

Get More Learning Materials Here : CLICK HERE www.studentbro.in

25. (a) Why were some members of the Constituent Assembly in favour of a strong Central Government ? Explain. *3*

OR

(b) Why is 'Objectives Resolution' of Jawahar Lal Nehru considered as a momentous resolution ? Explain. *3*

26. "One of the most striking features of Bhakti tradition was the presence of women." Explain this statement with examples from Alvar and Nayanar traditions. *3*

27. Examine the views of Chinese travellers on the people considered outside the Varna system in ancient India. *3*

SECTION C

(Long-Answer Type Questions) ***3×8=24***

28. (a) Why were stupas built ? Describe some of the sculptural features of the Stupa at Sanchi. *2+6=8*

OR

(b) Enumerate the salient architectural features of the Stupa at Sanchi. What role was played by the Begums of Bhopal in the preservation of this Stupa ? Explain. *4+4=8*

29. (a) Explain the life of women in the Mughal rural society. *8*

OR

(b) "Land revenue was the economic mainstay of the Mughal Empire." Explain this statement. *8*

30. (a) Analyse the strengths and limitations of the following sources to reconstruct the political career of Mahatma Gandhi : *4×2=8*

(i) Writing and Speeches

(ii) Autobiographies

(iii) Government Records

(iv) Newspapers

OR

(b) "Mahatma Gandhi converted the National Movement into a Mass Movement." Evaluate this statement in the context of 'Quit India Movement'. *8*

Get More Learning Materials Here : CLICK HERE www.studentbro.in

खण्ड घ
(स्रोत-आधारित प्रश्न) *3×4=12*

31. दिए गए स्रोत को पढ़िए और नीचे दिए गए प्रश्नों के उत्तर दीजिए : *1+1+2=4*

ग़रीब किसान

यहाँ बर्नियर द्वारा ग्रामीण अंचल में कृषकों के विषय में दिए गए विवरण से एक उद्धरण दिया जा रहा है :

> हिंदुस्तान के साम्राज्य के विशाल ग्रामीण अंचलों में से कई केवल रेतीली भूमियाँ या बंजर पर्वत ही हैं । यहाँ की खेती अच्छी नहीं है और इन इलाकों की आबादी भी कम है । यहाँ तक कि कृषियोग्य भूमि का एक बड़ा हिस्सा भी श्रमिकों के अभाव में कृषिविहीन रह जाता है; इनमें से कई श्रमिक गवर्नरों द्वारा किए गए बुरे व्यवहार के फलस्वरूप मर जाते हैं । ग़रीब लोग जब अपने लोभी स्वामियों की माँगों को पूरा करने में असमर्थ हो जाते हैं, तो उन्हें न केवल जीवन-निर्वहन के साधनों से वंचित कर दिया जाता है, बल्कि उन्हें अपने बच्चों से भी हाथ धोना पड़ता है, जिन्हें दास बना कर ले जाया जाता है । इस प्रकार ऐसा होता है कि इस अत्यंत निरंकुशता से हताश हो किसान गाँव छोड़कर चले जाते हैं ।
>
> इस उद्धरण में बर्नियर राज्य और समाज की प्रकृति से संबंधित यूरोप में प्रचलित समकालीन विवादों में भाग ले रहा था, और उसका प्रयास था कि मुगलकालीन भारत से संबंधित उसका विवरण यूरोप में उन लोगों के लिए एक चेतावनी का कार्य करेगा जो निजी स्वामित्व की "अच्छाइयों" को स्वीकार नहीं करते थे ।

(31.1) फ्राँस्वा बर्नियर द्वारा लिखित पुस्तक का नाम लिखिए । *1*

(31.2) बर्नियर के अनुसार मुगल भारत और यूरोप में मूलभूत अंतर क्या था ? *1*

(31.3) उपमहाद्वीप में किसानों द्वारा सामना की जाने वाली समस्याओं का उल्लेख कीजिए । *2*

32. दिए गए स्रोत को पढ़िए और नीचे दिए गए प्रश्नों के उत्तर दीजिए : *1+1+2=4*

भाड़ा-पत्र

जब किसान पर ऋण का भार बहुत बढ़ गया तो वह ऋणदाता का ऋण चुकाने में असमर्थ हो गया । अब ऋणदाता के पास अपना सर्वस्व – जमीन, गाड़ियाँ, पशुधन देने के अलावा कोई चारा नहीं था । लेकिन पशुओं के बिना वह आगे खेती कैसे कर सकता था । इसलिए उसने जमीन और पशु भाड़े पर ले लिए । अब उसे उन पशुओं के लिए, जो मूल रूप से उसके अपने ही थे, भाड़ा चुकाना पड़ता था । उसे एक भाड़ा-पत्र (किरायानामा) लिखना पड़ता था जिसमें यह साफ तौर पर कहा जाता था कि ये पशु और गाड़ियाँ उसकी अपनी नहीं हैं । विवाद छिड़ने पर, ये दस्तावेज़ न्यायालयों में मान्य होते थे ।

Get More Learning Materials Here : CLICK HERE www.studentbro.in

SECTION D
(Source-Based Questions) *3×4=12*

31. Read the given source and answer the questions that follow : *1+1+2=4*

The Poor Peasant

An excerpt from Bernier's description of the peasantry in the countryside :

> Of the vast tracts of country constituting the empire of Hindustan, many are little more than sad, or barren mountains, badly cultivated, and thinly populated. Even a considerable portion of the good land remains untilled for want of labourers; many of whom perish in consequence of the bad treatment they experience from Governors. The poor people, when they become incapable of discharging the demands of their rapacious lords, are not only often deprived of the means of subsistence, but are also made to lose their children, who are carried away as slaves. Thus, it happens that the peasantry, driven to despair by so excessive a tyranny, abandon the country.

In this instance, Bernier was participating in contemporary debates in Europe concerning the nature of state and society, and intended that his description of Mughal India would serve as a warning to those who did not recognise the "merits" of private property.

(31.1) Name the book authored by Francois Bernier. *1*

(31.2) What was the fundamental difference between Mughal India and Europe according to Bernier ? *1*

(31.3) Mention the problems faced by the peasants of the subcontinent. *2*

32. Read the given source and answer the questions that follow : *1+1+2=4*

Deeds of Hire

When debts mounted the peasant was unable to pay back the loan to the moneylender. He had no option but to give over all his possessions – land, carts, and animals – to the moneylender. But without animals he could not continue to cultivate. So he took land on rent and animals on hire. He now had to pay for the animals which had originally belonged to him. He had to sign a deed of hire stating very clearly that these animals and carts did not belong to him. In cases of conflict, these deeds could be enforced through the court.

Get More Learning Materials Here : CLICK HERE www.studentbro.in

नीचे एक ऐसे ही दस्तावेज़ का नमूना दिया गया है जो नवंबर 1873 में एक किसान ने हस्ताक्षरित किया था (यह दक्कन दंगा आयोग के अभिलेखों से उद्धृत है) :

> मैंने आपको देय ऋण के खाते में, आपको अपनी लोहे के धुरों वाली दो गाड़ियाँ, साज-सामान और चार बैलों के साथ बेची हैं... मैंने इस दस्तावेज़ के तहत उन्हीं दो गाड़ियों और चार बैलों को आपसे भाड़े पर लिया है । मैं हर माह आपको चार रुपए प्रति माह की दर से उनका किराया (भाड़ा) दूँगा और आपसे आपकी अपनी लिखावट में रसीद प्राप्त करूँगा । रसीद न मिलने पर मैं यह दलील नहीं दूँगा कि किराया नहीं चुकाया गया है ।

(32.1) अंग्रेजों द्वारा बम्बई-दक्कन में लागू की गई भू-राजस्व प्रणाली का नाम लिखिए । *1*

(32.2) किसानों पर ऋण का भार क्यों बढ़ गया था ? *1*

(32.3) यह भाड़ा-पत्र किसानों और ऋणदाताओं के बीच संबंध में क्या स्पष्ट करता है ? व्याख्या कीजिए । *2*

33. दिए गए स्रोत को पढ़िए और नीचे दिए गए प्रश्नों के उत्तर दीजिए : *1+1+2=4*

अब तक खोजी गई प्राचीनतम प्रणाली

नालियों के विषय में मैके लिखते हैं : "निश्चित रूप से यह अब तक खोजी गई सर्वथा संपूर्ण प्राचीन प्रणाली है ।" हर आवास गली की नालियों से जोड़ा गया था । मुख्य नाले गारे में जमाई गई ईंटों से बने थे और इन्हें ऐसी ईंटों से ढँका गया था जिन्हें सफ़ाई के लिए हटाया जा सके । कुछ स्थानों पर ढँकने के लिए चूना पत्थर की पट्टिका का प्रयोग किया गया था । घरों की नालियाँ पहले एक हौदी या मलकुंड में खाली होती थीं जिसमें ठोस पदार्थ जमा हो जाता था और गंदा पानी गली की नालियों में बह जाता था । बहुत लंबे नालों में कुछ अंतरालों पर सफ़ाई के लिए हौदियाँ बनाई गई थीं । यह पुरातत्त्व का एक अजूबा ही है कि "मलबे, मुख्यतः रेत के छोटे-छोटे ढेर सामान्यतः निकासी के नालों के अगल-बगल पड़े मिले हैं जो दर्शाते हैं... कि नालों की सफ़ाई के बाद कचरे को हमेशा हटाया नहीं जाता था ।"

अर्नेस्ट मैके, *अर्ली इंडस सिविलाइज़ेशन, 1948*

जल-निकास प्रणालियाँ केवल बड़े शहरों तक ही सीमित नहीं थीं, बल्कि ये कई छोटी बस्तियों में भी मिली थीं । उदाहरण के लिए, लोथल में आवासों के निर्माण के लिए जहाँ कच्ची ईंटों का प्रयोग हुआ था, वहीं नालियाँ पकी ईंटों से बनाई गई थीं ।

(33.1) अर्नेस्ट मैके कौन था ? *1*

(33.2) नालियों के पास मिले रेत के छोटे-छोटे ढेर क्या प्रदर्शित करते हैं ? *1*

(33.3) निचले शहर की 'ग्रिड' पैटर्न की व्याख्या कीजिए । *2*

Get More Learning Materials Here : CLICK HERE www.studentbro.in

The following is the text of a deed that a peasant signed in November 1873, from the records of the Deccan Riots Commission :

> I have sold to you, on account of the debt due to you, my two carriages having iron axles, with their appurtenances and four bullocks ... I have taken from you on hire under (this) deed the very same two carriages and four bullocks. I shall pay every month the hire thereof at Rupees four a month, and obtain a receipt in your own handwriting. In the absence of a receipt I shall not contend that the hire has been paid.

(32.1) Name the Land Revenue Settlement imposed in Bombay Deccan by the British. *1*

(32.2) Why did the debts mount on peasants ? *1*

(32.3) What does this hire deed explain about the relationship between the peasants and the moneylenders ? Explain. *2*

33. Read the given source and answer the questions that follow : *1+1+2=4*

The Most Ancient System Yet Discovered

About the drains, Mackay noted : "It is certainly the most complete ancient system as yet discovered." Every house was connected to the street drains. The main channels were made of bricks set in mortar and were covered with loose bricks that could be removed for cleaning. In some cases, limestone was used for the covers. House drains first emptied into a sump or cesspit into which solid matter settled while waste water flowed out into the street drains. Very long drainage channels were provided at intervals with sumps for cleaning. It is a wonder of archaeology that "little heaps of material, mostly sand, have frequently been found lying alongside drainage channels, which shows ... that the debris was not always carted away when the drain was cleared."

FROM ERNEST MACKAY, *Early Indus Civilisation,* 1948

Drainage systems were not unique to the larger cities, but were found in smaller settlements as well. At Lothal for example, while houses were built of mud bricks, drains were made of burnt bricks.

(33.1) Who was Ernest Mackay ? *1*

(33.2) What do the little heaps of material found alongside drainage channels show ? *1*

(33.3) Explain the term 'grid' pattern of the lower town. *2*

Get More Learning Materials Here : CLICK HERE www.studentbro.in

खण्ड ङ

(मानचित्र-आधारित प्रश्न) *5*

34. (34.1) **भारत** के दिए गए राजनीतिक रेखा-मानचित्र (पृष्ठ 23 पर) में, निम्नलिखित को उपयुक्त चिह्नों से अंकित कीजिए और उनके नाम लिखिए : *3×1=3*

(i) धौलावीरा – विकसित हड़प्पा पुरास्थल

(ii) मगध – महाजनपद

(iii) (क) दिल्ली – मुगलों का राजधानी शहर

अथवा

(ख) विजयनगर – 14वीं शताब्दी का साम्राज्य

(34.2) इसी राजनीतिक रेखा-मानचित्र में भारतीय राष्ट्रीय आंदोलन के दो केन्द्र A और B अंकित किए गए हैं । उन्हें पहचानिए और उनके निकट खींची गई रेखाओं पर सही नाम लिखिए । *2*

नोट : *निम्नलिखित प्रश्न केवल **दृष्टिबाधित परीक्षार्थियों** के लिए प्र. सं. **34** के स्थान पर हैं :*

(34.1) भारत में किन्हीं दो बौद्ध स्थलों के नाम लिखिए । *2*

(34.2) भारतीय राष्ट्रीय आंदोलन के किन्हीं दो केन्द्रों के नाम लिखिए । *2*

(34.3) (क) मुगलों के नियंत्रण में किसी एक क्षेत्र का नाम लिखिए । *1*

अथवा

(ख) मुगल साम्राज्य के किसी एक राजधानी शहर का नाम लिखिए । *1*

Get More Learning Materials Here : CLICK HERE www.studentbro.in

SECTION E
(Map-Based Questions) *5*

34. (34.1) On the given political outline map of **India** (on page 23), locate and label the following with appropriate symbols : *3×1=3*

(i) Dholavira – A Harappan site

(ii) Magadh – Mahajanapada

(iii) (a) Delhi – Capital city of Mughals

OR

(b) Vijayanagara – Empire of 14th century

(34.2)

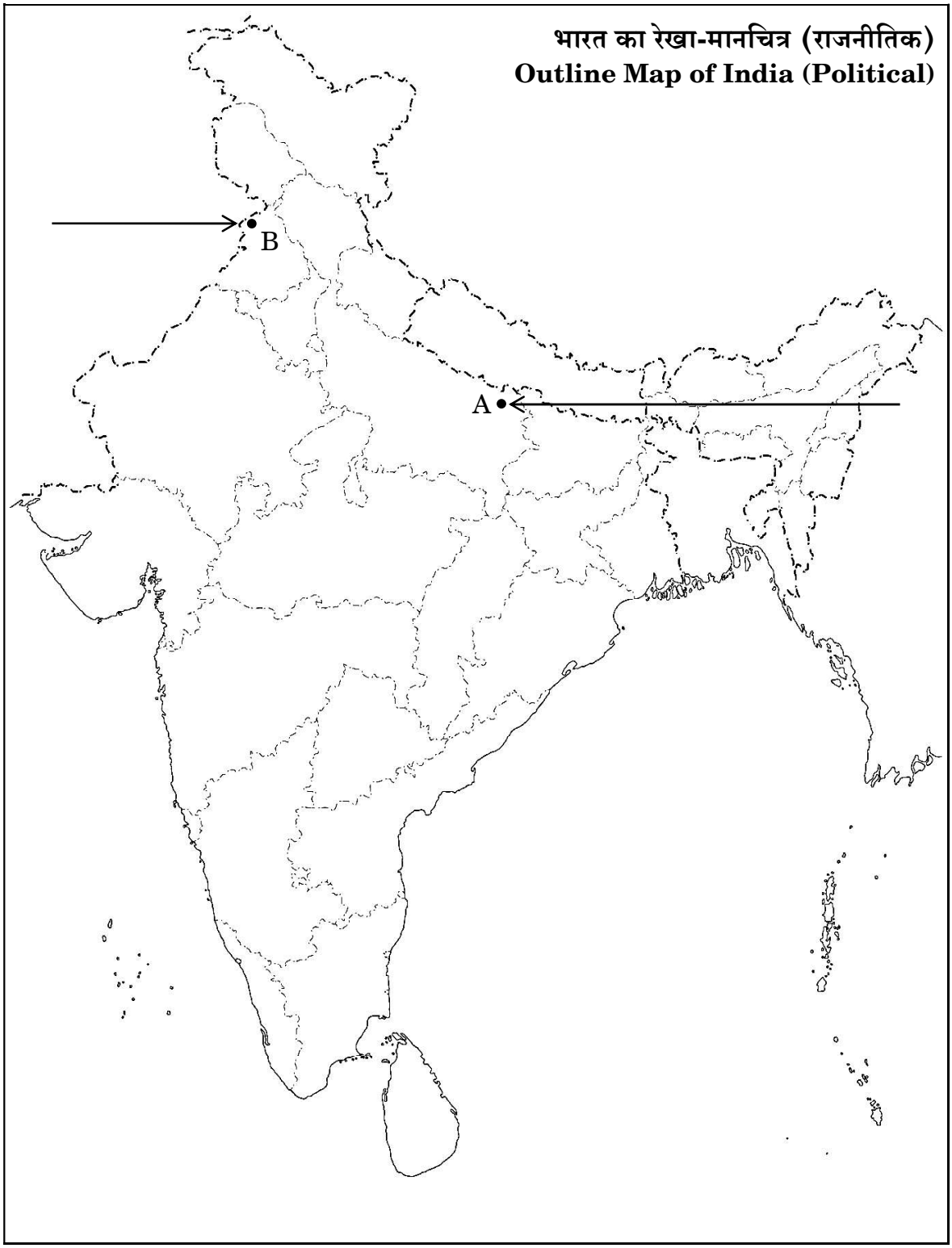

On the same outline map, two places have been marked A and B, which are centres of the Indian National Movement. Identify them and write their correct names on the lines drawn near them. *2*

Note : *The following questions are for the* ***Visually Impaired Candidates*** *only, in lieu of Q. No.* ***34*** *:*

(34.1) Name any two Buddhist sites in India. *2*

(34.2) Name any two centres of the Indian National Movement. *2*

(34.3) (a) Name any one territory under the control of the Mughals. *1*

OR

(b) Name any one capital city of the Mughal Empire. *1*

Get More Learning Materials Here : CLICK HERE www.studentbro.in

Get More Learning Materials Here : CLICK HERE www.studentbro.in

प्रश्न सं. 34 के लिए

For question no. 34

Get More Learning Materials Here : CLICK HERE www.studentbro.in

Marking Scheme
Strictly Confidential
(For Internal and Restricted use only)
Senior Secondary School Supplementary Examination, July- 2023
SUBJECT NAME: History SUBJECT CODE: 027 PAPER CODE:61/C/2

General Instructions: -

1	You are aware that evaluation is the most important process in the actual and correct assessment of the candidates. A small mistake in evaluation may lead to serious problems which may affect the future of the candidates, education system and teaching profession. To avoid mistakes, it is requested that before starting evaluation, you must read and understand the spot evaluation guidelines carefully.
2	**"Evaluation policy is a confidential policy as it is related to the confidentiality of the examinations conducted, Evaluation done and several other aspects. Its' leakage to public in any manner could lead to derailment of the examination system and affect the life and future of millions of candidates. Sharing this policy/document to anyone, publishing in any magazine and printing in News Paper/Website etc may invite action under various rules of the Board and IPC."**
3	Evaluation is to be done as per instructions provided in the Marking Scheme. It should not be done according to one's own interpretation or any other consideration. Marking Scheme should be strictly adhered to and religiously followed. **However, while evaluating, answers which are based on latest information or knowledge and/or are innovative, they may be assessed for their correctness otherwise and due marks be awarded to them. In class-XII, while evaluating two competency-based questions, please try to understand given answer and even if reply is not from marking scheme but correct competency is enumerated by the candidate, due marks should be awarded.**
4	The Marking scheme carries only suggested value points for the answers.These are in the nature of Guidelines only and do not constitute the complete answer. The students can have their own expression and if the expression is correct, the due marks should be awarded accordingly.
5	The Head-Examiner must go through the first five answer books evaluated by each evaluator on the first day, to ensure that evaluation has been carried out as per the instructions given in the Marking Scheme. If there is any variation, the same should be zero after delibration and discussion. The remaining answer books meant for evaluation shall be given only after ensuring that there is no significant variation in the marking of individual evaluators.
6	Evaluators will mark(√) wherever answer is correct. For wrong answer CROSS 'X" be marked. Evaluators will not put right (✓)while evaluating which gives an impression that answer is correct and no marks are awarded. **This is most common mistake which evaluators are committing.**
7	If a question has parts, please award marks on the right-hand side for each part. Marks awarded for different parts of the question should then be totaled up and written in the left-hand margin and encircled. This may be followed strictly.
8	If a question does not have any parts, marks must be awarded in the left-hand margin and encircled. This may also be followed strictly.
9	If a student has attempted an extra question, answer of the question deserving more marks should be retained and the other answer scored out with a note **"Extra Question"**.
10	No marks to be deducted for the cumulative effect of an error. It should be penalized only once.
11	A full scale of marks _____80_____(example 0 to 80/70/60/50/40/30 marks as given in Question Paper) has to be used. Please do not hesitate to award full marks if the answer

Get More Learning Materials Here : CLICK HERE www.studentbro.in

	deserves it.
12	Every examiner has to necessarily do evaluation work for full working hours i.e., 8 hours every day and evaluate 20 answer books per day in main subjects and 25 answer books per day in other subjects (Details are given in Spot Guidelines).
13	Ensure that you do not make the following common types of errors committed by the Examiner in the past:- Giving more marks for an answer than assigned to it. ● Wrong totaling of marks awarded on an answer. ● Wrong transfer of marks from the inside pages of the answer book to the title page. Wrong question wise totaling on the title page. ● Leaving answer or part thereof unassessed in an answer book. ● ● Wrong totaling of marks of the two columns on the title page. ● Wrong grand total. ● Marks in words and figures not tallying/not same. ● Wrong transfer of marks from the answer book to online award list. ● Answers marked as correct, but marks not awarded. (Ensure that the right tick mark is correctly and clearly indicated. It should merely be a line. Same is with the X for incorrect answer.) ● Half or a part of answer marked correct and the rest as wrong, but no marks awarded.
14	While evaluating the answer books if the answer is found to be totally incorrect, it should be marked as cross (X) and awarded zero (0)Marks.
15	Any un assessed portion, non-carrying over of marks to the title page, or totaling error detected by the candidate shall damage the prestige of all the personnel engaged in the evaluation work as also of the Board. Hence, in order to uphold the prestige of all concerned, it is again reiterated that the instructions be followed meticulously and judiciously.
16	The Examiners should acquaint themselves with the guidelines given in the "**Guidelines for spot Evaluation**" before starting the actual evaluation.
17	Every Examiner shall also ensure that all the answers are evaluated, marks carried over to the title page, correctly totaled and written in figures and words.
18	The candidates are entitled to obtain photocopy of the Answer Book on request on payment of the prescribed processing fee. All Examiners/Additional Head Examiners/Head Examiners are once again reminded that they must ensure that evaluation is carried out strictly as per value points for each answer as given in the Marking Scheme.

Get More Learning Materials Here : CLICK HERE www.studentbro.in

CBSE SUPPLEMENTARY EXAMINATION

HIDTORY (027) MARKING SCHEME -2023 JULY

SET-61/C/2

Q.NO	VALUE POINTS	PG	MM
	SECTION- A (MCQ)		**21x1=21**
1.	b-A-II, B-III, C-IV, D-I	86	1
2.	b-Alexander Cunningham	19	1
3.	d-Raja Gotami –Puta Siri Satakani	63	1
4.	b-Kushana Dynasty	44	1
5.	a-Most inscriptions were in Prakrit Language	29	1
6.	d-(i), (ii)and (iii)	37	1
7.	c-Brihadishvara temple-Thanjavur	172	1
8.	b-Mohammad-Bin-Tughlaq	118	1
9.	b-NalayiraDivyaprabhandham	144	1
10.	b-Hardinge	294	1
11.	d-Santhals defeated the Paharias and British in the Revolt	272	1
12.	a- Kudirai Chettis	172	1
13.	b- Dargah of Shaikh Salim Chishti in Fatehpur Sikri For **Visually Impaired Candidates** a-Guru Arjan Dev	160 163	1
14.	a-Both Assertion (A) and Reason (R) are true and Reason (R) is the correct explanation of the Assertion (A).	408	1
15.	c- B Pocker Bahadur-Madras	416	1
16.	d-A-II, B-I, C-IV, D-III	198-213	1
17.	d- Limitation Law	283	1
18.	c- He settled disputes and dispensed judgements.	293	1
19.	b-Bhima	65	1
20.	b-Residuary subjects	423	1
21.	d- Al-Biruni has described the coconut and Paan.	126	1

Get More Learning Materials Here : CLICK HERE www.studentbro.in

	Section B **Short Answer Type Questions**		**6x3=18**
22.	**Why was the sixth century BCE often regarded as a major turning point in early Indian History? Explain.** i. This era was associated with early states, cities, ii. This era was associated with the growing use of iron iii. The development of coinage was there **iv.** It also witnessed the growth of diverse systems of thought, including Buddhism and Jainism. **v.** From c. sixth BCE Inscriptions engraved on hard surfaces such as stone, metal or pottery vi. The sixth century BCE is known for the rise of the sixteen Mahajanpadas Like Vajji ,Taxila ,etc. vii. Any other relevant point Any three points to be explained	29	3
23.	**(a) Examine the uniqueness of the fortification of the Vijayanagar empire** i. Forts of Vijayanagar encircled not only the city but also its agricultural hinterland and forests. ii. The outermost wall linked the hills surrounding the city. The masonry construction was slightly tapered. iii. No mortar or cementing agent was employed anywhere in the construction iv. The stone blocks were wedge shaped, which held them in place. v. The inner portion of the walls was of earth packed with rubble. Square or rectangular bastions projected outer wards. vi. It incorporated the agricultural tracts vii. Between the first, second and the third walls there were	177-178	3

Get More Learning Materials Here : CLICK HERE www.studentbro.in

	cultivated fields, gardens and houses” viii. Usually, rulers adopted proper arrangements for large granaries within fortified areas. ix. Abdur Razzaq mentioned sever lines of forts. x. The rulers of Vijayanagar adopted a more expensive and elaborate method of protecting the agricultural belt itself by incorporating agricultural tracts in the fort. xi. A second line of fortification went around the inner core of the urban complex. xii. A third line surrounded the Royal Centre, within which each set of major buildings was surrounded by its own high walls. xiii. The fort was entered through well-guarded gates leading to the major roads. xiv. Gateways were with defined architectural features. xv. Any other relevant point Any three points to be Explained **OR**		
	(b) Analyze the contribution of Colin Mackenzie towards the history of Vijayanagar. i. The ruins at Hampi were brought to light in 1800 by an engineer and antiquarian named Colonel Colin Mackenzie. ii. He was appointed as the first Surveyor General of India iii. In order to understand India’s past to make governance of the colony easier he surveyed many historic sites. iv. He observed regional customs and traditions that would benefit the English East India Company in its administration. v. He prepared the first survey map of the site. vi. Any other relevant point Any three points to be explained	170-171	3

Get More Learning Materials Here : CLICK HERE www.studentbro.in

24.	**Who introduced Subsidiary Alliance? Describe the provisions of this Alliance.** A. Subsidiary Alliance was a system introduced by **Lord Wellesley** in 1798 **B. PROVISIONS** i. All the Indian rulers who became the ally of the East India company and had signed on this alliance had to follow terms ii. According to the alliance the ally would be protected by the British. iii. A British armed contingent would be stationed in a territory of the king, who had signed on this alliance. iv. The ally would have to provide the resources for maintaining this contingent. v. The ally could enter into agreements with other rulers or engage in warfare only with the permission of the British. vi. The ally had to keep the resident who was the representative of the Governor General. vii. Any other relevant point Any three points to be explained	296	1+2=3
25.	**(a) Why were some members of the Constituent Assembly in favour of a strong Central Government? Explain.** i. The need for strong government had been reinforced by the events of partition. ii. Many leaders like Jawaharlal Nehru, B R Ambedkar, Gopalaswami Ayyangar, Balakrishna Sharma etc. advocated for strong Centre. iii. Ambedkar had declared that he wanted "a strong and united Centre much stronger than the Center we had created under the Government of India Act of 1935." iv. Gopalaswami Ayyangar reminded the members of the riots and	424	3

Get More Learning Materials Here : CLICK HERE www.studentbro.in

	violence that was ripping the nation apart, declared that the Centre should be made as strong as possible. v. Balakrishna Sharma from United Province reasoned at length that only a strong Centre could plan for wellbeing of the country. vi. Mobilization of the available resources only through strong Centre vii. Centre can do proper administration and defend the country against aggression. **viii.** Any other relevant point Any three points to be explained **OR**		
	(b) Why is 'Objectives Resolution' of Jawaharlal Nehru considered as a momentous resolution? Explain. Jawaharlal Nehru introduced the Objectives Resolution and it was a momentous resolution as i. It outlined the defining ideals of the Constitution of independent India ii. It provided the framework within which the work of Constitution making was to proceed. iii. It proclaimed India to be an Independent Sovereign Republic. iv. It guaranteed its citizens justice, equality and freedom. v. It assured adequate safeguard for minorities, backward and tribal, areas and depressed and other backward classes. vi. In outlining these objectives Nehru placed the Indian experiment in a broad historical perspective. vii. Any other relevant point Any three points to be explained	411	3

Get More Learning Materials Here : CLICK HERE www.studentbro.in

26.	**"One of the striking features of the Bhakti tradition was the presence of women" Explain this statement with examples from Alvar and Nayanar traditions.** **A. ANDAL- ALVAR WOMAN DEVOTEE** i. Andal, a woman Alvar, whose compositions were widely sung (and continue to be sung to date). ii. Andal saw herself as the beloved of Vishnu; her verses express her love for the deity. iii. Her compositions posed a challenge to patriarchal norms. iv. Any other relevant point **B. KARIKKAL AMMAIYAR- NAYANAR WOMAN DEVOTEE** i. Karaikkal Ammaiyar, a devotee of Shiva, adopted the path of extreme asceticism in order to attain her goal. ii. Her compositions were preserved within the Nayanar tradition. iii. She renounced their social obligations, but did not join an alternative order or become nuns. iv. Her very existence and compositions posed a challenge to patriarchal norms. v. Any other relevant point Any two points from each woman devotee	144-145	1.5+ 1.5=3
27.	**Examine the views of Chinese travelers on the people considered outside the Varna system in ancient India.** i. Chinese Buddhist monk Fa Xian wrote that "untouchables" had to sound a clapper in the streets so that people could avoid seeing them. ii. Another Chinese pilgrim, Xuan Zang observed that executioners and scavengers were forced to live outside the city. iii. They had to live outside the village.	66	3

Get More Learning Materials Here : CLICK HERE www.studentbro.in

	iv. According to them a few scriptures mentioned the rules for life as: a) They had to use discarded utensils. b) They had to wear clothes of the dead c) They had to wear only ornaments made of iron. d) They could not walk about in villages and cities at night. e) They had to dispose of the dead bodies of those who had no relatives. f) They had to serve as executioners. v. Any other relevant point Any three points to be explained		
	SECTION C (Long – Answer Type Questions)		**3x8=24**
28.	**(a)Why were stupas built? Describe some of the sculptural features of the stupa at Sanchi.** **<u>A Why were the stupas built?</u>** i. The stupas were the sacred place or mounds where relics of the Buddha such as his bodily remains or objects used by him were buried ii. Asoka distributed portions of the Buddha's relics to every important town and ordered the construction of stupas over them. **<u>B.Sculptural features of the stupa at Sanchi.</u>** i. The sculptures at Sanchi are stories which depict scenes from Jatakas. ii. There were stories of 'Vessantara Jataka' where the prince gives up everything to the Brahmana and goes to live in forest with his wife and children. iii. An empty seat represents meditation of the Buddha iv. Stupa represented the Maha Parinibbana. v. Wheel stood for the first sermon delivered by Buddha at Sarnath.	96,99-103	2+6=8

Get More Learning Materials Here : CLICK HERE www.studentbro.in

	vi. Tree symbolizes an event in the life of the Buddha, where he got enlightenment. vii. Some other sculptures found at Sanchi were not directly inspired by Buddhist ideas. viii. These include beautiful women known as Shalabhanjika swinging from the edge of the gateway, holding onto a tree. ix. Many animals were also carved to create lively scenes to attract viewers. For example, elephant was carved which signified strength and wisdom. x. Another figure found at Sanchi stupa is that of Maya the mother of Buddha or popular goddess Gajalakshmi. xi. The motif of a serpent was found at Sanchi. xii. James Fergusson, a modern art historian considered Sanchi as the center of tree and serpent worship**.** xiii. Any other relevant point Any six points to be explained **OR**		
	(b)Enumerate the salient architectural features of the stupa at Sanchi. What role was played by the begums of Bhopal in the preservation of this stupa? Explain. **A. <u>Architectural features of the stupa at Sanchi.</u>** i. The stupa (a Sanskrit word meaning a heap) originated as a simple semi-circular mound of earth, later called anda. ii. Gradually, it evolved into a more complex structure, balancing round and square shapes. **iii.** Above the anda was the harmika, a balconylike structure that represented the abode of the gods. **iv.** Arising from the harmika was a mast called the yashti, often	83 & 96-97	4+4=8

Get More Learning Materials Here : CLICK HERE www.studentbro.in

	surmounted by a chhatri or umbrella. **v.** Around the mound was a railing, separating the sacred space from the secular world. vi. Any other relevant point Any four points to be explained **B- <u>Role of Begums of Bhopal in the preservation of this stupa</u>** i. Sanchi stupa was discovered in the nineteenth century. At that time mound and three gates were in good condition only fourth was lying on the spot. ii. Shahjahan Begum of Bhopal took a wise decision to make plaster cast copies to please Europeans (England and Paris). This resulted in the original remain at the state. iii. She and her successor Sultan Jahan Begum, provided money for the preservation of the ancient site. iv. The rules also built Museum, guesthouse and funded the publication of the volumes of John Marshall **v.** Any other relevant point Any four points to be explained		
29.	**Explain the life of women in the Mughal rural society.** i. Women had to work shoulder to shoulder with men in the fields. ii. Men tilled and ploughed, while women sowed, weeded, threshed and winnowed the harvest. iii. A gendered segregation between the home (for women) and the world (for men) was not possible iv. Menstruating women, for instance, were not allowed to touch the plough or the potter's wheel in western India, or enter the groves. v. Artisanal tasks such as spinning yarn, sifting and kneading clay for pottery, and embroidery were among the many aspects of production dependent on female labour.	206-207	8

Get More Learning Materials Here : CLICK HERE www.studentbro.in

	vi. The more commercialized the product, the greater the demand on women's labour to produce it. vii. Few went to the houses of their employers or to the markets if necessary. Women were considered an important resource in agrarian society also because they were child bearers in a society dependent on labour. viii. At the same time, high mortality rates among women – owing to malnutrition, frequent pregnancies, death during childbirth – often meant a shortage of wives. ix. Marriages in many rural communities required the payment of bride-price rather than dowry to the bride's family. x. Remarriage was considered legitimate both among divorced and widowed women. xi. The importance attached to women as a reproductive force also meant that the fear of losing control over them was great. xii. Women were kept under strict control by the male members of the family and the community. xiii. They could inflict draconian punishments if they suspected infidelity on the part of women. xiv. Documents from Western India – Rajasthan, Gujarat and Maharashtra – record petitions sent by women to the village panchayat, seeking redress and justice. xv. Wives protested against the infidelity of their husbands or the neglect of the wife and children by the male head of the household, xvi. Women petitioned to the panchayat, their names were excluded from the record: the petitioner was referred to as the mother, sister or wife of the male head of the household. xvii. Amongst the landed gentry, women had the right to inherit property. Instances from the Punjab show that women, including		

Get More Learning Materials Here : CLICK HERE www.studentbro.in

	widows, actively participated in the rural land market as sellers of property inherited by them. xviii. Hindu and Muslim women inherited zamindaris which they were free to sell or mortgage. **xix.** Women zamindars were known in eighteenth-century Bengal. xx. Any other relevant point Any eight points to be explained **OR**		
	"Land revenue was the economic mainstay of the Mughal Empire. " Explain the statement. i. Revenue was very important for the state to create an administrative system to ensure control over agricultural production, and to fix and collect revenue from across the empire. ii. This system included the office of the diwan who was responsible for supervising the fiscal system of the empire. iii. Revenue officials and record keepers penetrated the agricultural domain and became a decisive agent in shaping agrarian relations. iv. The land revenue arrangements consisted of two stages: - First, assessment (Jama), Second the actual collection (hasil) v. Akbar decreed ordered amil-guzar or revenue collector that he should strive to make cultivators pay in cash or Kind. vi. There were many methods were used in Kind as Kankut, Batai or Khet-bata , Lang batai vii. Amin was an official responsible for ensuring that imperial regulations were carried out in the provinces. viii. Both cultivated and cultivable lands were measured in each province during Mughal empire though it was difficult to measure the land as there were many forested areas.	213-215	8

Get More Learning Materials Here : CLICK HERE www.studentbro.in

	ix. The Mughal administrative system had at its apex a military cum-bureaucratic apparatus (mansabdari) which was responsible for looking after the civil and military affairs of the state. Some mansabdars were paid in cash (naqdi), while the majority of them were paid through assignments of revenue (jagirs) **x.** In Mughal empire the land was categorized in these types: - Polaj. Parauti, Chachar. Banjar xi. Any other relevant point Any eight points to be explained		
30.	**(a) Analyze the strengths and limitations of the following sources to reconstruct the political career of mahatma Gandhi:** **(i) Writing and speeches** a. Writings and speeches of Mahatma Gandhi and his contemporaries, including both his associates and his political adversaries. b. Within these writings we need to distinguish between those that were meant for the public and those that were not. c. Speeches allow us to hear the public voice of an individual, while private letters give us a glimpse of his or her private thoughts. d. Mahatma Gandhi regularly published in his journal, Harijan, letters that others wrote to him. Nehru edited a collection of letters written to him during the national movement and published A Bunch of Old Letters. e. Any other relevant point **(ii) Autobiographies** a. Gandhi's autobiography, which he had titled 'My experiments with Truth' b. Autobiographies give us an account of the past that is often rich in human detail, they are retrospective accounts written	367-373	4x2=8

Get More Learning Materials Here : CLICK HERE www.studentbro.in

very often from memory.

c. They tell us what the author could recollect, what he or she saw as important, or was keen on recounting or how a person wanted his or her life to be viewed by others.

d. Any other relevant point

(iii) Government records

a. Government records, for the colonial rulers kept close tabs on those they regarded as critical of the government.

b. The Fortnightly Reports for the period of the Salt March you will notice that the Home Department was unwilling to accept that Mahatma Gandhi's actions had evoked any enthusiastic response from the masses.

c. The march was seen as a drama, an antic, a desperate effort to mobilize people who were unwilling to rise against the British and were busy with their daily schedules, happy under the Raj.

d. Letters and reports written by policemen and other officials were secret at the time; but now can be accessed in archives.

e. Any other relevant point

(iv) Newspapers

a. Contemporary newspapers, published in English as well as in the different Indian languages, which tracked Mahatma Gandhi's movements and reported on his activities, also represented what ordinary Indians thought of him.

b. Newspapers, published in English as well as in the different Indian languages, which tracked Mahatma Gandhi's movements and reported on his activities, and also represented what ordinary Indians thought of him.

c. Newspaper was published by people who had their own

Get More Learning Materials Here : CLICK HERE www.studentbro.in

	political opinions and world views. d. These ideas shaped what was published and the way events were reported. e. The accounts that were published in a London newspaper would be different from the report in an Indian nationalist paper f. Any other relevant point Any two points to be explained from each source. **OR** **(b) "Mahatma Gandhi converted the National Movement into a Mass Movement." Evaluate this statement in the context of 'Quit India Movement'.** i. After the failure of the Cripps Mission, Mahatma Gandhi decided to launch his third major movement against British rule. ii. This was the "Quit India" campaign, which began in August 1942. iii. Although Gandhiji was jailed at once, younger activists organized strikes and acts of sabotage all over the country. iv. Particularly active in the underground resistance were socialist members of the Congress. v. In several districts, such as Satara in the west and Medinipur in the east, "independent" governments were proclaimed. vi. The British responded with much force, yet it took more than a year to suppress the rebellion. vii. "Quit India" was genuinely a mass movement, bringing into its ambit hundreds of thousands of ordinary Indians. viii. It especially energized the young who, in very large numbers, left their colleges to go to jail. ix. Parallel governments were formed. x. Gandhiji and other important leaders were arrested and jailed.	363	8

Get More Learning Materials Here : CLICK HERE www.studentbro.in

	xi. It spread under others and socialist leaders xii. They organized strikes and acts of sabotage all over the country. xiii. It was a mass movement in which thousands of students and ordinary Indians joined together for freedom. XIV. Any other relevant point Any eight points to be explained		
	SECTION D (SOURCE –Based Questions)		**3x4=12**
31.	***THE POOR PEASANT*** *An excerpt from Bernier's description of the peasantry in the countryside:* *Of the vast tracts of country constituting the empire of Hindustan, many are little more than sand, or barren mountains, badly cultivated, and thinly populated. Even a considerable portion of the good land remains untilled for want of laborer; many of whom perish inconsequence of the bad treatment they experience from Governors. The poor people, when they become incapable of discharging the demands of their rapacious lords, are not only often deprived of the means of subsistence, but are also made to lose their children, who are carried away as slaves. Thus, it happens that the peasantry, driven to despair by so excessive a tyranny, abandon the country.* *In this instance, Bernier was participating in contemporary debates in Europe concerning the nature of state and society, and intended that his description of Mughal India would serve as a warning to those who did not recognize the "merits" of private property.* **(31.1) Name the book authored by Francois Bernier. (1)** He authored "Travels in the Mughal empire"	131	1+1+2=4

Get More Learning Materials Here : CLICK HERE www.studentbro.in

	(31.2) What was the fundamental difference between Mughal India and Europe according to Bernier? (1) i. According to Bernier, one of the fundamental differences between Mughal India and Europe was the lack of private property in the Indian society as he had a firm belief in the virtues of private property. ii. He thought that the Mughal Emperor owned all land unlike Europe system iii. Mughal land ownership was averse to any long-term investment in the sustenance and expansion of production unlike Europe. iv. The absence of private property prevented the emergence of the class of 'improving' landlords as it was in Western Europe to maintain and improve the land. **v.** It had ruined the agriculture and oppressed the peasants vi. Any other relevant point Any one point to be explained **(31.3) Mention the problems faced by the peasants of the subcontinent. (2)** i. The poor people, when they become incapable of discharging the demands of their rapacious lords. They were deprived of the means of subsistence, ii. They were also made to lose their children, who are carried away as slaves. iii. The peasantry driven to despair by so excessive a tyranny, abandoned the country iv. Any other relevant point Any two points to be explained		
32.	***Deeds of hire***	283	1+1+2=4

Get More Learning Materials Here : CLICK HERE www.studentbro.in

When debts mounted the peasant was unable to pay back the loan to the moneylender. He had no option but to give over all his possessions – land, carts, and animals – to the moneylender. But without animals he could not continue to cultivate. So, he took land on rent and animals on hire. He now had to pay for the animals which had originally belonged to him. He had to sign a deed of hire stating very clearly that these animals and carts did not belong to him. In cases of conflict, these

deeds could be enforced through the court. The following is the text of a deed that a peasant signed

in November 1873, from the records of the Deccan Riots Commission: I have sold to you, on account of the debt due to you, my two carriages having iron axles, with their appurtenances and four bullocks … I have taken from you on hire under (this) deed the very same two carriages and four bullocks. I shall pay every month the hire thereof at Rupees four a month, and obtain a receipt in your own handwriting. In the absence of a receipt, I shall not contend that the hire had been paid.

(32.1) Name the Land Revenue settlement imposed in the Bombay Deccan by the British. (1)

Land Revenue settlement imposed in the Bombay Deccan was the Ryotwari Settlement.

(32.2) Why did the debt mount on Peasants? (1)

i. Revenue demand was very high and when harvest was poor, it was impossible to pay.

ii. In 1830's, prices fell sharply, famine struck and due to these cattle in deccan were killed and half of human population died.

iii. So, the problem became very severe, but the unpaid revenue mounted.

vi. Any other relevant point

Get More Learning Materials Here : CLICK HERE www.studentbro.in

	Any one point to be explained **(32.3) What does this hire deed explain about the relationship between the peasants and the moneylenders? Explain. (2)** i. Peasants got deeper and deeper into debt and now they were utterly dependent on moneylender for survival ii. There was customary rule that interest charged cannot be more than principal amount of loan. iii. But in colonial rule this law was broken and now ryots started to see money lenders as devious and deceitful. iv. They complained of moneylenders manipulating laws and forging accounts. v. To tackle this problem, British in 1859 passed Limitation Law but moneylenders now forced ryot to sign a new bound every 3 years in which total unpaid balance of last loan was entered as principal amount and interest was charged on it. vi. Any other relevant point Any two points to be explained.		
33.	***<u>The most ancient system yet discovered</u>*** *About the drains, MacKay noted: "It is certainly the most complete ancient system as yetdiscovered." Every house was connected to the street drains. The main channels were made of bricks set in mortar and were covered with loose bricks that could be removed for cleaning. In some cases, limestone was used for the covers. House drains first emptied into a sump or cesspit into which solid matter settled while waste water flowed out into the street drains. Very long drainage channels were provided at intervals with sumps for cleaning. It is a wonder of*	7	1+1+2=4

Get More Learning Materials Here : CLICK HERE www.studentbro.in

archaeology that "little heaps of material, mostly sand, have frequently been found lying alongside drainage channels, which shows … that the debris was not always carted away when the drain was cleared".
FROM ERNEST MACKAY, Early Indus Civilization, 1948.

Drainage systems were not unique to the larger cities, but were found in smaller settlements as well. At Lothal for example, while houses were built of mud bricks, drains were made of burnt bricks.

(33.1) Who was Earnest Mackay? (1)

i. Earnest MacKay was an archaeologist
ii. He wrote Early Indus civilization
iii. He elaborated on drainage system of Indus valley civilization
iv. Any other relevant point

Any one point to be explained

(33.2) What do the little heaps of material found alongside drainage channels show? (1)

i. The little heaps of material found alongside of drainage Channels show that
ii. There was a proper system of cleaning
iii. A very long drainage channels were provided at intervals with sumps for cleaning
iv. It also showed that debris was not always carted away when the drain was cleared
v. Any other relevant point

Any one point to be explained

(33.3) Explain the term 'grid' pattern of the lower town. (2)

The 'grid' meant

i. Roads and streets were lain out along an approximate grid pattern

Get More Learning Materials Here : CLICK HERE www.studentbro.in

	ii. They were intersecting at right angles iii. It seems that streets with drains were laid out first and then houses built along them **iv.** Domestic waste water was connected with the street drains to flow **v.** Any other relevant point Any two points to be explained		
	SECTION E **(Map based Questions)**		**5**
34.	34.1) On the given political outline map of India (on page 23), locate and label the following with appropriate symbols. (i) Dholavira –A Harappan site (ii) Magadha- Mahajanapada (iii) (a) Delhi-Capital city of Mughals OR (b)Vijayanagara-Empire of 14th century **SEE ATTACHED MAP** (34.2) On the same outline map, two places have been marked A and B,which are centers of the Indian National Movement. Identify them and write their correct names on the lines drawn near them. **SEE ATTACHED MAP** **Note:** The following questions are for the **Visually Impaired Candidates** only, in lieu of Q. No.**34:** (34.1) Name any two Buddhist sites in India **NagarjunaKonda, Sanchi, Amaravati, Lumbini, Nasik, Bharhut, Bodhgaya, Ajanta.**		3x1=3 2 2

Get More Learning Materials Here : CLICK HERE www.studentbro.in

	(Any two) (34.2) Name any two centers of the Indian National Movement **Champaran, Kheda, Ahmedabad, Banaras, Amritsar, ChauriChaura, Lahore, Bardoli, Dandi, Bombay (Quit India Resolution), Karachi. (Any two)** (34.3) (a) Name any one territory under the control of the Mughals. **Delhi, Agra, Panipat, Amber, Ajmer, Lahore, Goa. (Any one)** **OR** (b)Name any one capital city of the Mughal Empire. **Delhi, Agra, Fatehpur Sikri Lahore (Anyone)**		2 1 1

Get More Learning Materials Here : CLICK HERE www.studentbro.in

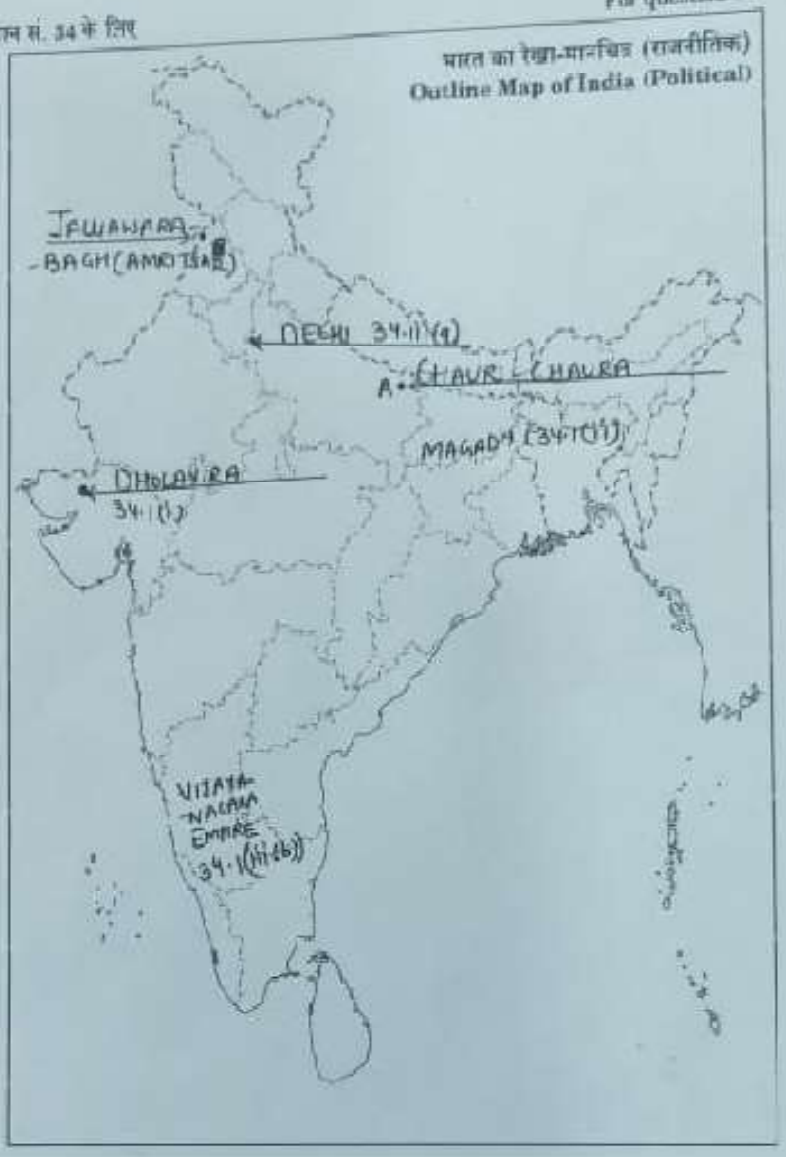

For question no. 34

प्रश्न सं. 34 के लिए

भारत का रेखा-मानचित्र (राजनीतिक)

Outline Map of India (Political)

Get More Learning Materials Here : CLICK HERE www.studentbro.in